Hvor mange er der?

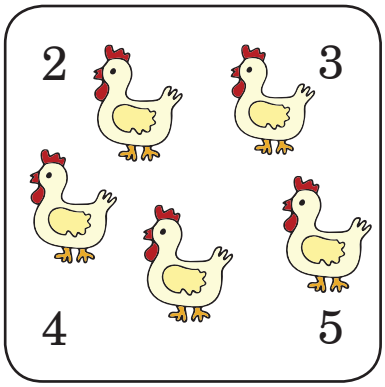

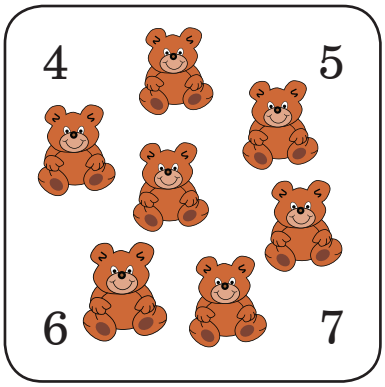

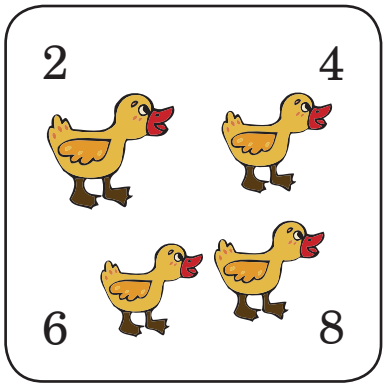

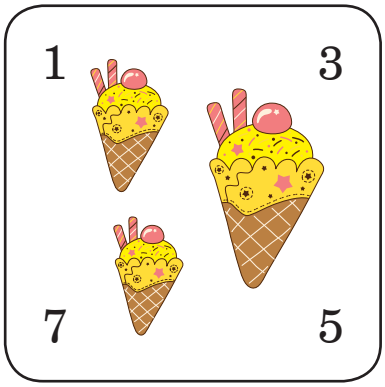

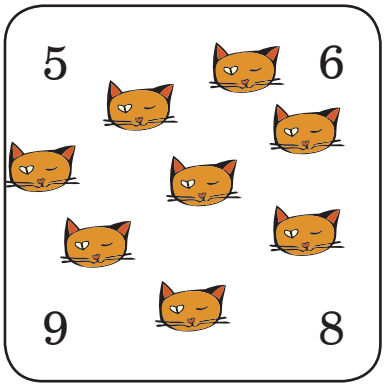

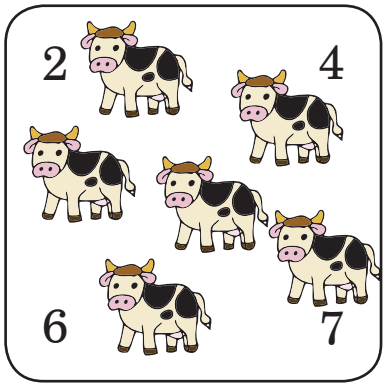

Sæt ◯ om det rigtige tal.

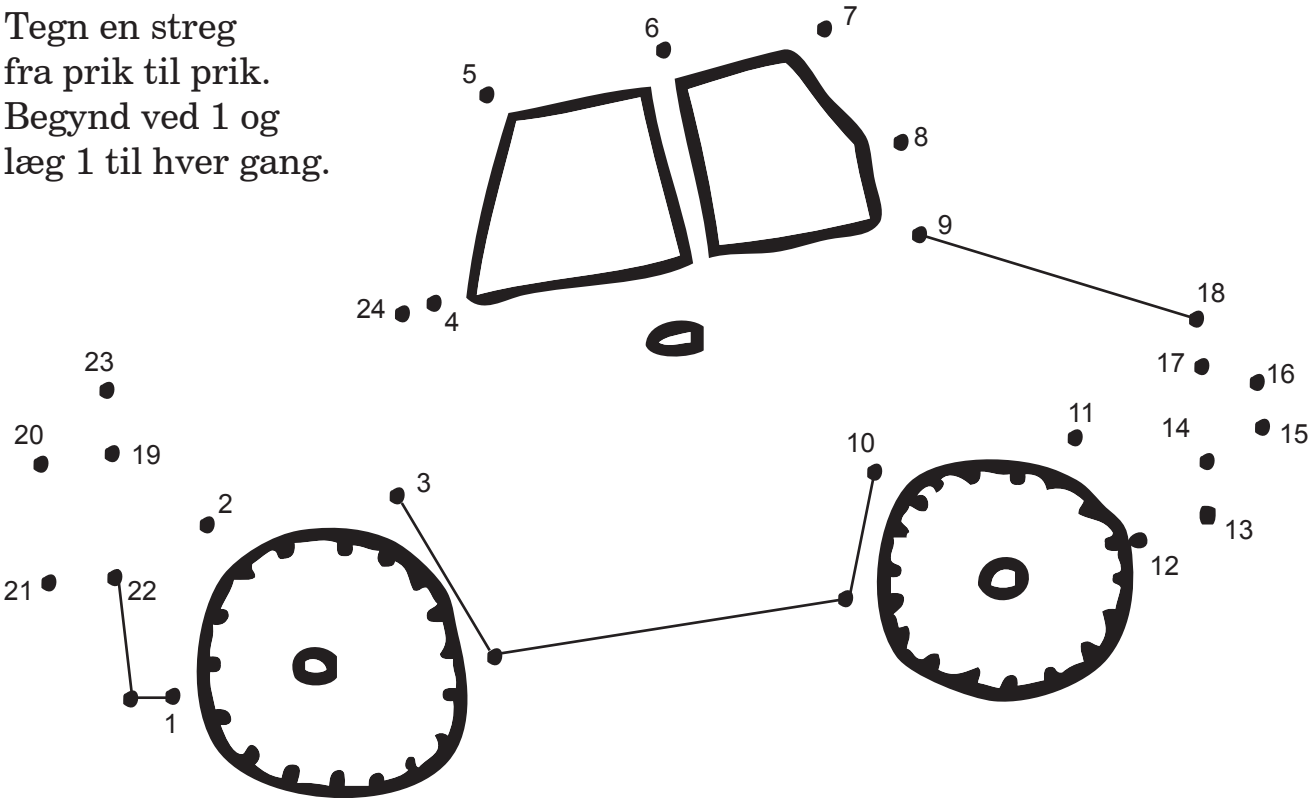

Tegn en streg
fra prik til prik.
Begynd ved 1 og
læg 1 til hver gang.

Copyright (c) Baskerville Forlag - DEPOTET og 123ABC-SKOLEN - www.baskerville.dk og www.123abc.dk